J. K. G. INTERNATIONAL SCHOOL, VIJAY NAGAR
PRACTICE PAPER
HALF YEARLY EXAMINATION (2017-18)
CLASS – V
ENGLISH

Time – 3 hrs. **M.M. 80**

General Instructions:

1.All questions are compulsory.

2.You may attempt any section at a time.

Section - A (Reading skills) **(8)**

Read the passage and answer the questions given below.

Many of us go for a morning walk because it is a healthy and a pleasant way to begin the day. Holidays, of course, are the best time for it. One can go on long leisurely walks.

Hiking is basically going on long walks for exercise and discovery. If you decide to take up hiking, the only equipment you need is a pair of comfortable and study shoes. Your school sports shoes are ideal for this purpose. Choose a different destination every day. Start early in the morning for fresh, clean air. Walk briskly. But avoid jogging as it will tire you out.

It's is a good idea to plan a circular route beginning from and ending at your hotel or lodge. This will help you see more places. If you wish to hike to a place far from your hotel, take a bus back. You can thus enjoy a long walk without tiring your self.

Q1 What is the difference between walking and hiking?

Q2 complete the sentence-

The ideal time for a walk is _____.

Q3 Why should jogging be avoided?

Q4 Make a sentence with the words given- a) ideal b) route

Q5 Which words in the passage mean the same as a) energetically b) solid

Section B (Writing skills)

II. Write a paragraph on any one of the following: **(5)**

Importance of cleanliness (or) Importance of time

III. Write an Application to the Principal of your school requesting to arrange extra classes for maths as your syllabus is lacking and exams are near by.

(or)

Write an Application to your Principal requesting her to exempt you from the fine that your library incharge had imposed on you for losing the book. (5)

IV.

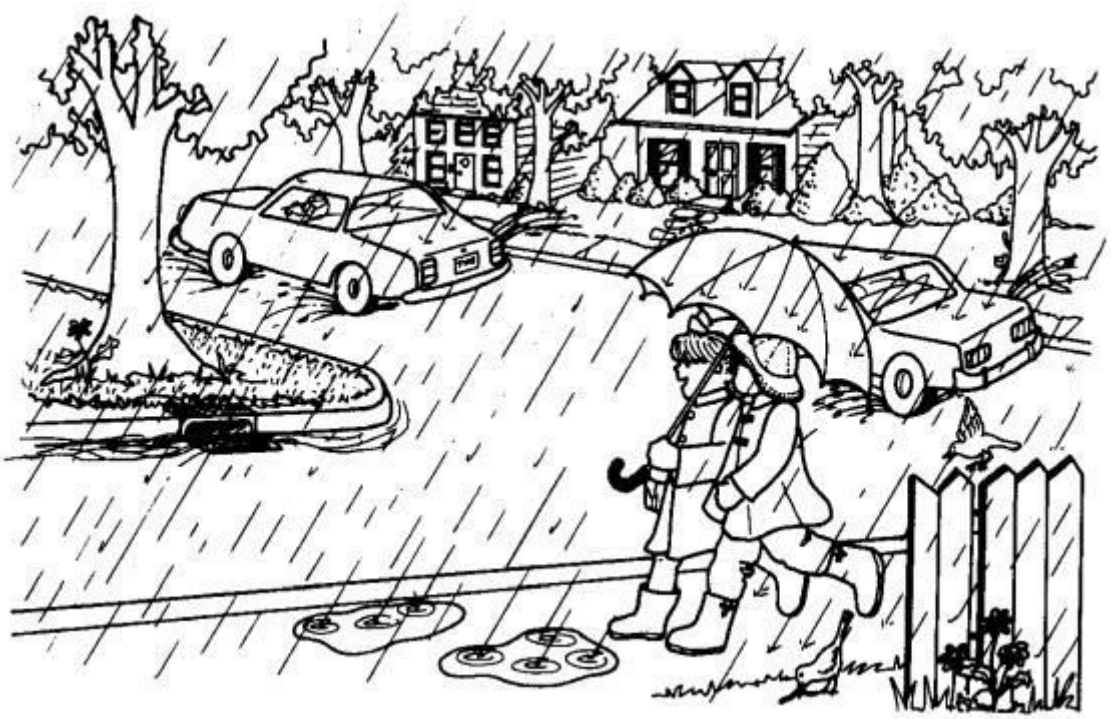

Write few sentences (in Paragraph) for the picture given below: **(5)**

Section - C (Grammar)

V Fill in the blanks with suitable pronoun : **(1*3=3)**

1. My brother has hurt _____.
2. _____ has stolen my bag?
3. Mrs and Mr James are reputed doctors. _____ live in Vikas Nagar.

VI. Fill in the blanks with suitable adjectives : **(1*3=3)**

1. The _____ princess married the ugly robber .(quality)
2. How _____ milk is there in the jug ? (quantity)
3. _____ son are you talking about ? (interrogative)

VII. Fill in the blanks with suitable degree of comparison : **(1*3=3)**

1.She is _____ than her sister. (smart)
2. June is the _____ month of the year. (hot)
3. Rahul is _____ than Dinesh. (thin)

VIII. Fill in the blanks with suitable articles: **(1*3=3)**

1. _____ rich are not always happy.
2. Dancing is ____ physical activity to burn _____ calories.

IX. Join the sentences with suitable conjunctions: **(1*3=3)**

1. I'm tired. I would like to rest.
2. They are poor. They are contented.
3. I want to eat bananas. Iam hungry .

X. Write the synonyms of the following : **(1*3=3)**

1. allow. 2.deny. 3.calm

XI. State the kind of noun-: **(1*3=3)**

1. Honesty is the best policy.
2. All the students came to school regularly.
3. The furniture is made of wood.

Section - D (Literature)

XI. Write the meanings of: **(1*3=3)**

teamwork , mutter, wander

XII. Make sentences: companion, confuse. **(1*2=2)**

XIII. Who said to whom : **(1*2=2)**

1.My fear returned. ! I went home again, believing that there was someone there.

2." I have never seen him before, " look at his long white beard and his wrinkled face.

XIV. Write the Rhyming words for the given words : **(1*2=2)**

Joy, race

XV. Complete the poem . **(2*2=4)**

Crying _____
is of no use. _____
until your _____
Then you can _____
and splash - splash - splash!

XVI. Answer in short : **(2*3=6)**

Q1. Who advised the birds to destroy the creeper?

Q2. Why did Robinson decide to go back to the shore?

Q3. What was the problem with Rip?

XV. Answer in detail (any two) : **(2*2=6)**

Q1. What kind of man was Rip Van Winkle?

Q2. What happened when the birds did not destroy the creeper?

XVI. Value based question **(2)**

Does time wait for anyone of us? What happens when we don't do the work at the given time?

XVII. Dictation **(1*5)**

XVIII. Complete the sentences- **(1*2=2)**

1. Rip Van Winkle was a _____.
2. Robinson Crusoe could not sleep because _____.

XIX. General awarenss - (5)

Q1.. What is the name of the new educational programme introduced in your school?

Q2. What are the various sports activities taught in your school?

J. K. G. INTERNATIONAL SCHOOL, VIJAY NAGAR
PRACTICE PAPER
HALF YEARLY EXAMINATION (2017-18)
CLASS – V
Hindi

Time – 3 hrs. **M.M. 80**

निर्देष–(क) सभी प्रश्न करने अनिवार्य हैं।
(ख) प्रश्न पत्र को ध्यान से पढ़कर प्रश्नों के उत्तर पुस्तिका में स्वच्छता से दिजिए।
(ग) लिखावट पर विशेष ध्यान दें।

(खण्ड क– अपिठत बोध)

प्र. 1. निम्नलिखित गद्यांश को ध्यानपूर्वक पढ़ो और पूछे गए प्रश्नों के सही उत्तर लिखिए 5

राम भरोसे बहुत आलसी था। वह सदा सोया रहता था। वह परिश्रम से अधिक भाग्य पर विश्वास रखता था। उसे विश्वास था कि कभी न कभी उसका भाग्य जागेगा। तब वह धनवान व्यक्ति बन जाएगा। इसी विश्वास के कारण वह आलसी बन गया था। एक बार राम भरोसे की मुलाकात एक महात्मा जी से हुई। उसने महात्मा जी से पूछा मेरा भाग्य कहाँ है ? बहुत दिनों से मैं अपने भाग्य के जागने का इंतजार कर रहा हूँ।

प्र. 1 राम भरोसे किस पर विश्वास करता था ?

(क) मेहनत पर( ) (ख) धन पर( )(ग) भाग्य पर ( )

प्र. 2 भाग्य पर विश्वास करने के कारण वह क्या बन गया ?

(क) आलसी( )(ख) धनवान ( )(ग) परिश्रमी ( )

प्र. 3 राम भरोसे ने अपने भाग्य के बारे में किससे पूछा ?

(क) मित्र से ( )(ख) महात्मा से( )(ग) राजा से ( )

प्र. 4 राम भरोसे हर वक्त क्या करता रहता था ?

(क) खाता रहता( )(ख) पढता रहता( )(ग) सोया रहता( )

प्र. 5 भाग्य शब्द का अर्थ है।

(क) किस्मत ( ) (ख) दुर्भाग्य( )(ग) भाग्यवान( )

(खण्ड ख– व्याकरण)

प्र. 2) दिए गए वाक्यों में सही और गलत लिखिए – **4**

क) पुरुष या स्त्री जाती का बोध कराने वाले शब्द लिंग कहलाते हैं।

ख) नदियों के नाम स्त्रीलिंग होते हैं ?

ग) कुछ शब्द स्त्रीलिंग और पुल्लिंग में समान होते हैं।

घ) लिंग के चार भेद होते हैं।

प्र 3) निम्नलिखित शब्दों के वचन बदलिए – **5**

1) बहन 2) कन्या 3) दवाई 4) लुटिया 5) गुरु

प्र 4) सही कारक चिह्नों से खाली स्थान भरिए – **4**

1) तारे आकाश ..... चमकते हैं।

2) जंगल ..... में बहुत से पशु पक्षी रहतें हैं।

3) बच्चे छत .....खेल रहे हैं।

4) माता जी चाकू .....फल काटती हैं।

प्र 5) सर्वनाम शब्द को छॉटिए एवं उसके भेद का नाम लिखिए – **4**

1) जो नहीं पढ़ेगा वो दण्ड़ पाएगा।

2) रमन क्या खा रहा है।

3) वह मेरी साइकिल है।

4) बाहर कोई आया है ?

प्र 6) क्रिया विशेषण शब्दों से वाक्य बनाइए– **4**

1) तेज 2) रोजाना 3) ध्यानपूर्वक 4) ज्यादा

प्र 7) दिए गए शब्दों के दो–दो पर्यायवाची लिखिए– **4**

1) गंगा 2) शरीर

प्र 8) दिए गए शब्दों के विलोम शब्द लिखिए– **5**

1) स्वामी 2)अनुज 3) आकाश 4) नूतन 5) आरंभ

(खण्ड ग– पाठ्य पुस्तक)

प्र 9) निम्नलिखित गद्यांश को पढकर नीचे लिखे प्रश्नों के उत्तर दिजिए – **5**

इस चमत्कार का रहस्य इस गुफा की छत में निहित बताया गया है।एक विचित्र प्रकार की चट्टान इस गुफा की छत का काम करती है। इस चट्टान को एक कोने से काट काटकर समतल करनें का प्रयास किया गया है पर कुछ दूर तक समतल करने के बाद चट्टान को बिल्कुल अनगढ छोड दिया गया है।

1) गद्यांश में किस गुफा की बात की गई है ?

2) चमत्कार का रहस्य कहॉ निहित है ?

3) चट्टान कैसी है ?

4) समतल करनें के बाद चट्टान को कैसे छोड दिया गया ?

5) 'विचित्र ' का अर्थ लिखिए।

प्र 10) पंक्तियॉ पूरी कीजिए– **5**

तॉगा हो या कोई .....

बस बाइक..... .....

निकली सब पर .....मेट्रो

कितनी तेज ..... मेट्रो

हम तेरे आभारी मेट्रो

प्र 11) निम्नलिखित शब्दों के अर्थ लिखिए – **5**

1) जलाशय 2) नेपथ्य 3) अद्भुत 4) उपकरण 5) अंदाज

प्र 12) निम्नलिखित प्रश्नों के उत्तर संक्षेप में दीजिए – **4**

1) तीनों मित्रों ने कंधों पर क्या लिया हुआ था ?

2) 'अजंता की गूँजती गुफाऍ 'पाठ के लेखक का नाम लिखिए ।

3) शबाना आजमी के दिमाग में क्या न समाता था ?

4) शबाना आजमी के पिता का क्या नाम था ?

प्र 13)निम्नलिखित प्रश्नों के उत्तर दीजिए – **4**

1) सिद्धार्थ शिकार क्यो नहीं खेलना चाहता था ?

2) मेट्रो को पटरानी क्यों कहा गया है ?

प्र 14) किसने किससे कहा ? **5**

1) मैनें तुम्हारे अब्बा का नाम अखबार में पढा है।

2) कितनी अच्छी बॉसुरी बजा रहा है कोई।

3) उठाओ अपना धनुष विश्व मित्र। (किसने कहा)

प्र 15) सामान्य ज्ञान प्रश्न – **5**

1.) भारत के राष्टपति व प्रधानमंत्री का नाम बताइए? 2

2) अपने विद्यालय के चारो सदनों के नाम लिखिए । 2

3) आपके शहर में कौन सी नदी बहती है? 1

प्र 16) मूल्यपरक प्रश्न – **2**

शिकार क्यों नही करना चाहिए अपनें विचार लिखिए।

(खण्ड घ – लेखन)

प्र 17) निम्नलिखित में से किसी एक विषय पर निबंध लिखिए – **5**

1) मेरी प्रिय ऋतु **या** 2) कंप्यूटर

प्र 18) निम्न में से किसी एक विषय पर पत्र लिखिए– **5**

क) अपने विद्यालय की प्रधानाचार्या को आवश्यक कार्य हेतु चार दिन का अवकाश पत्र लिखिए।

या

ख) परीक्षा में सफलता के लिए मित्र को बधाई पत्र लिखिए।

J. K. G. INTERNATIONAL SCHOOL, VIJAY NAGAR
PRACTICE PAPER
HALF YEARLY EXAMINATION (2017-18)
CLASS – V
MATHS

Time – 3 hrs. **M.M. 80**

Instructions :

- All questions are compulsory.
- Read carefully and do neatly
- The question paper consists of 30 questions divided into 4 sections
- **Section A** contains 5 questions of 1 mark each , **Section B** contains 7questions of 2 marks each , **section C** contains 8 questions of 3 marks each , **Section D** contains 8 questions of 4 marks each. **Section E –**General Awareness(Reasoning) contains 2 questions of 5 marks

SECTION – A **(5 X 1)**

Q.1. _____ ÷ 21575 = 0

Q.2. 1800 x 0 x 23 = _____

Q.3. The only even prime number is _____

Q.4. Express 0.15 as a fraction

Q.5. Largest chord of the circle is _____

SECTION – B **(7X 2)**

Q.6. Write the roman numerals form

(a) DL + CC = _____ **(b) M - DXVI = _____**

Q.7. Divide 10140660 by 356

Q.8. Find the HCF of 217 , 385 and 735 .

Q.9. If 47 X 36 = 1692 , Find the product :

(a) 4.7 X 3.6 = _____ **(b) 0.47 X 36 = _____**

Q.10. Find the sum of $5\frac{3}{4}$ and $2\frac{5}{6}$.

Q.11. Express 36 Km / h in m/s.

Q.12. By using protractor draw an angle of 125^0

SECTION – C **(8 X 3)**

Q.13. A train carries 1450 passengers. How many people can travel in 325 such trains ?

Q.14. Find the LCM of 72 , 90 and 48.

Q.15.(a) Reduce 3.125 into lowest form .

(b) Write 27.75 in Expanded form.

Q.16.Simplify : 4.568 + 1.37 + 3.308 - 5.509

Q.17 Find the product : $5\frac{1}{8}$ X 4

Q.18 Solve $\frac{9}{20} + \frac{13}{15} + \frac{27}{30}$

Q.19. Draw the pair of : (a) parallel lines (b) Perpendicular lines

Q.20. The product of two numbers is 9787024, If one number is 2743, What is the other number?

SECTION – D (8 X 4)

Q.21. The HCF of two numbers is 29 and their LCM is 435 . If one number is 87 , Find the other number.

Q.22. (a)Arrange 0.007 , 0.701 , 0.107 , 0.710 in Ascending order .

(b) Micky has Rs. 100.08 . While suraj has Rs. 100.80 .Who has got more money and how much ?

Q.23. (a) Find the reciprocal of $\frac{21}{8}$

(b) Find the value : $2\frac{1}{5} \div 2\frac{3}{4}$

Q.24. 1 Kg of rice costs Rs. 75.50 . What will be the cost of 4 Kg of rice ?

Q.25. Find the quotient : 4.956 by 2.36

Q.26.

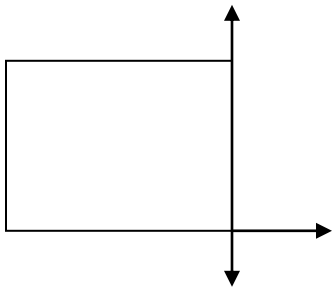

Name the lines , rays and line segments in the given figure.

Q.27. How much time will it take to cover a distance 80m at a speed of 36 km/ hr ?Describe the importance of cleanness in public places, such as railway station , bus stop etc.

Q.28. A milkman has three bigger cans of capacity 6 litres , 12 litres and 21 litres of pure milk . A jug is filled with whole number of times from each can . What is the capacity of the jug . What value is depicted by the milkman by providing pure milk ?

SECTION – E (5)

Q.29.

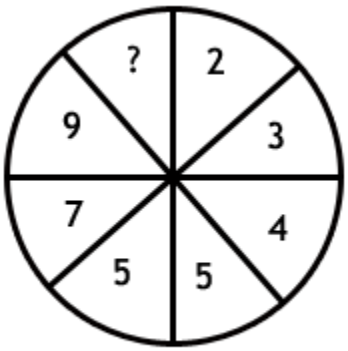

Number Puzzle: Which number replaces the question mark

www.allindiaexams.in

Q.30.

Rahul put his timepiece on the table in such a way that at 6 P.M. hour hand points to North. In which direction the minute hand will point at 9.15 P.M. ?

A.South-East
B.South
C.North
D.West

J. K. G. INTERNATIONAL SCHOOL, VIJAY NAGAR
PRACTICE PAPER
HALF YEARLY EXAMINATION (2017-18)
CLASS – V
SCIENCE

Time – 3 hrs. **M.M. 80**

General Instructions:
1. All questions are compulsory.
2. Write the answer neatly.
3. Marks are indicated against all the questions.

Q1. Multiple choice questions- 1x5=5

a) Which of the following is a rabi crop?
1) Wheat 2)Rice 3) Maize
b) Which one of these is not a chemical fertilizer?
1)Urea 2)Cow dung 3) Nitrate
c) Solid butter changing to liquid is
1) Boiling 2)Melting 3) Freezing
d) It is a metamorphic rock
1) Granite 2)Marble 3)shale
e) Which of the following is not a constituent of soil

1)clay 2) Sand 3)Plastic

Q2) Fill in the blanks 1x6=6

a) When we _____ Water, it changes into ice .
b) Obsidian is formed by quick _____ of lava
c) Metamorphic means a,_____ of form .
d) _____ are omnivores .
e) Soil provides useful _____ to the plants.
F) Use splint and _____ in case of fracture in arm.

Q3) Match the following- 1x5= 5

a) Root	Soil conservation
b) Lime stone	Hill slopes
c) Gypsum rock	Carrot
d) Terrace farming	Calcite
e) Embankment	Soft rock

Q4) True or False against the statement- 1x5 = 5

a) First aid can only be given by doctors.
b) Roads signs are meant for bus drivers only .
c) All things are made up of matter ..
d) Melting of ice is a physical change.
e) Shale is a smooth rock .

Q5) Name the following 1x5 = 5

a) The things you must have in a first aid box _____
b) **A** metal we use in our daily life _____

c) All matter takes up space and has _____

d)Natural agent of soil erosion,_____

e) Ship of the desert _____

Q6) Answer the following questions **1x8=8**

a) Name two plants that grow from their under ground stem ,

b) Name the injection given by doctor to treat snake bite

c) What is looped around the neck to support the fractured arm ?

d) Name two liquid substances .

e) What is magma ?

f) Write two examples of igneous rock .

g) Name upper most layer of soil .

h) Do all animals move in the same way?

Q7) Answer the following questions **2x6 = 12**

a)What is vegetative propagation ?

b)What do you mean by sling ?

c)What happens to the particles of water when heated ?

d)Give two examples of aquatic animal .

e)Define sedimentary rock .

f)What is camouflage ?

Q8) Answer the following questions **3x3= 9**

a) What are the differences between monocot and dicot seeds.

b) Mention one use of each i) Marble ii) Shale iii) Sand stone

c) We cannot breathe in water but fish can breathe easily in water. Why?

Q8)Answer the following questions - 5x4=20

a) What are crops ?Write three ways by which crops can be protected

b) Draw the five important road signs .

c) Liquids adjust their size and shape to any type of container in which they are kept. i) How can a liquid take the shape of the container in which it is kept?
ii) What can you learn from liquids ?

d)Draw the diagram of different types of feathers. Write two uses of feathers.

Q10) General Awareness Questions **5x1=5**

a) Name the planets where scientists hope to find life.

b) Which ancient specie's fossil is discovered in Mexico recently?

c) Is there any speed difference between the surface and core of sun?

d) Who develop synthetic cell?

e) Which industry creates maximum environmental pollution?

J. K. G. INTERNATIONAL SCHOOL, VIJAY NAGAR
PRACTICE PAPER
HALF YEARLY EXAMINATION (2017-18)
CLASS – V
SOCIAL SCIENCE

Time – 3 hrs. **M.M. 80**

General Instructions:
1. All questions are compulsory.
2. Write the answer neatly.
3. Marks are indicated against all the questions.

Q1.Choose the correct answer:- **(8)**

(i) This meridian is also called the international date line—
(a) 180 (b)360 (c)90

(ii)What type of climate does the coastal areas have---
(a) Hot (b) cold (c) moderate

(iii)Where are the pygmies found ---
(a) Malaysia (b)India (c) Congo Basin

(iv)How many terraces does the Nishat Bagh have---
(a) 11 (b) 12 (c) 16

(v)There are ____ levels of government in India---
(a) 6 (b) 2 (c) 3

(vi)On 21 March , we have ___ equinox----
(a) Spring (b)Autumn (c) winter

(vii)Each state is headed by---
(a) President (b)Prime Minister (c) Governor

(viii)What are the gateways of Sanchi Stupa called ---
(a) Toranas (b) Gopurams (c) Chariots

Q2. Say Whether True or False--- **(8)**

1.The Frigid Zone is the coldest zone.( )
2.The country that is known as the land of rising sun is India.( )
3.Latitudes are the imaginary lines drawn parallel to the equator and run from east to west.( )
4.Baolis are houses . ( )
5.Akbar's tomb is found in Delhi.( )
6.The Chief Minister is the real head of the central government.( )
7.In the equatorial forest region the tree grows and shed leaves at the same time.( )
8.The tallest tree forms a canopy.( )

Q3. Fill in the blanks--- **(8)**

1.The Iron Pillar is an _____ marvel.
2.The _____ is the head of the government of India.
3.The equatorial forest region has no _____ seasons.
4.The revolution of the Earth around the sun causes _____.
5.The prime Meridian passes through _____ near London.
6.The two end points of the axis of the Earth are called the _____.
7.Famous _____ snakes are found in the Amazon Basin.

8.India has ____ union territories.

Q4. Unscramble the words to make the correct answer :- (8)

1. He/she is the nominal head of the state. (**ORRNGOEV**)_____
2. The Sun Temple is located at this place. (**KKNROA**)_____
3. This is also called 4 o' clock rain.(**PRIATOCL HUDTENRTOSRM**)_____
4. This is the movement of the earth on its axis.(**OTTRIOAN**)_____
5. It means main.(**RIPME**)_____
6. This affects the climate of a place. (**UMHIDYTI**)_____
7. These people initiated plantation agriculture. (**UROEEAPNS**)_____
8. These forests are also called Evergreen forests.(**QUAEOTIRLA)_____**

Q5. Match the following:- (6)

A	B
1. Places near the sea	a. Practiced by Amazon Indians .
2. Shifting Agriculture	b. carry moisture.
3. Mandu Fort	c. Gupta rulers.
4. Gold coins	d. Madhya Pradesh.
5. Central Government	e. Sanchi Stupa
6. Ashoka	f. Prime minister.

Q6. Very Short Question-Answers :- (10)

a. What is the measurement of Prime Meridian ?
b. Write any one factor that affect the climate of a place?
c. Name any one crop grown on plantation farm?
d. What causes the day and night on earth?
e. Who laid the foundation of Qutb Minar ?
f. What are the three levels of government in India?
g. Which meridian is also called the Great Circle?
h. Who is the supreme commander of the defence forces?
i. Where is the Meenakshi Temple located?
j. Which continents fall in equatorial forest region?

Q7. Long Question-Answers :- (15)

a) What is composition of the Supreme Court?
b) Write a short note on the Sanchi stupa?
c) What kinds of animals are found in the equatorial region ?
d) Describe the torrid zone .
e) What are the spring and autumnal equinoxes?
g) State the importance of the International Date Line.

Q8. Value Based Question:- (3)

In your school you are supposed to write a short note on buildings of Japan, but you don't know where Japan is. Your friend told you to take help of imaginary lines on globe. Which and how can these line help you.
What quality of your friend is shown here?

Q9. Draw diagram to show the following :- **(4)**

a) Heat zones of the earth.

b) Summer solstice

Q10. On the map of world locate the following:— **(5)**

a) Prime Meridian b) Indian Ocean c) Pacific Ocean

c) Arctic ocean e) Tropic of capricorn

Q11. General Knowledge Questions: **(5)**

1. What is the full form of GST?
2. Which country signed three agreements to boost energy, economic ties with China recently?
3. Who inaugurated Swasth Bachche Swasth Bharat Programme.
4. Which currency denomination notes are going to be released by the RBI recently?
5. Name the First Indian to go space.