J.K.G. INTERNATIONAL SCHOOL, VIJAY NAGAR

FINAL EXAMINATION

SAMPLE PAPER (2017-18)

CLASS --VII

TIME: 3Hrs. M.M.80

SACTION --A (READING :15 MARKS)

1. Read the following passage and answer the questions based on it. (8)

Children should be educated without pressure then should enter into adulthood free from damaging effects of tradition and fear. free expression of thought should be given to the children. a child once asked Krishnamurthy, is it your hobby to give lecture ? don't you get tired of talking ? why are you doing it ? Krishnamurthy replied "I am glad you asked the question. you know if you love something , you get never tired of it. I mean love in which there is no desire of wanting something out of it . if you are talking you are getting something out of it: money ,reward, sense of your importance; then there is weariness. then it has no meaning because it is only self fulfillment, but if there is love in your heart ,it is like a fountain , always giving fresh water."

Q.A-- How children should be educated?

Q.B-- What type of expression should be given to the children?

Q.C--Which quality of Krishnamurthy excited the child?

Q.D--Why Krishnamurthy was glad?

Q.E-- What is the core message of Krishnamurthy's reply?

Q.F-- Write the synonym of -- self-fulfillment.

Q.G--Write the antonym of weariness.

Q.H-- Give a suitable title to the passage.

2. Read the following passage and answer the questions based on it. (7)

From the beginning, Galileo had the habit of thinking for himself and testing out things by practical experiment. Aristotle, the Greek scholar, had stated that if two different weights of the same material fell from the same height, the heavier weight would reach the ground sooner than the lighter one.

This seems true enough, doesn't it? So, it did to the learned men of Galileo's time. Moreover, they held Aristotle in great respect and could never think of questioning the truth of anything he had said. Now Aristotle in great respect and could never think of questioning the truth of anything he had said. Now Aristotle was a very great scholar and thinker of the ancient world, nevertheless, not all that he said was true.

Galileo questioned Aristotle's statement about falling bodies He held that two different weights of the same material would fall at the same speed and reach the ground at the same time. The teacher at the university laughed at him, but Galileo said he would prove that what he said was right.

Question-

1- Complete the sentence
    a. He held that _____
2- Who was Aristotle?
3- What did Galileo question?
4- Find words from the passage which mean the following:
    a. A very learned person (paragraph a). _____
    b. Mocked at (paragraph c)._____
5- Give a suitable title to the above passage. _____

Section B (Writing Section)

Q 3 You are Vikas Sharma. Write a letter to the health officer about the outbreak of cholera in you locality. (5)

Q4 You are Arun . You have recently won the prize of best class presentater award. Share your feelings to your father through e-mail who has gone abroad for some official purpose. (5)

Q5 Develop a story on the basis of given outlines:- (5)

A fierce lion_____kills many animals everyday_____animals go to him_____request _____one animal a day_____ turn of a hare_____Well _____late _____king of the forest _____jumps into the well _____animals are happy.

Section C (Grammar Section)

Q 6 Fill the blanks with the correct form of verb given in the brackets as directed: (3)

1.William Shakespeare _____more than hundred sonnets.(compose)

2.We _____not _____for your health .(present ,pray)

3.Yesterday she _____her bag down.(put)

Q7 Fill in the blanks with suitable adjectives: (3)

1.Delhi is _____from here than Kolkata.

2.It was the _____moment of my life.

3.Which is the _____river in the world?

Q8 Fill in the blanks with suitable conjunction: (3)

1.I shall have finished the work _____i was at home.

2.He is very healthy _____he can not walk even a mile.

3.Hurry up _____you will miss the bus.

Q9 The following passage has not been edited. There is one error in each sentence which is underlined. Make two column and write incorrect by replacing correct one. (5)

1.Morning walk is the best way to <u>starting</u> our day.

2.We wake <u>down</u> early and reach the garden.

3.In early hours cool breeze <u>blowed</u>.

4.The sight <u>was</u> very charming.

5.Everything <u>on</u> the garden looks very fresh.

Q10 Write suitable meaning of the following homophones: (3)

accept, except, expect.

Q11Rearrange the following Jumbled words to form a meaningful sentences: (3)

1- below eight/children/not /are/allowed.

2- would/no/like/sight/one/to/such/see/a.

3- kind/very/it/is/to/me/help/you/of.

Section D (Literature Section) S

Q12 Read the given lines and answer the following question: (3)

Weavers ,weaving solemn and still,

What do you weave in the moonlight chill?

White as a feather and white as a cloud,

We weave a dead man's funeral shroud.

(a) Why during chilled moonlight weavers were weaving so white garment?

(b) What do you understand by solemn and still?

(c) What is the name of the poem and poetess?

Q13 Answer the following questions briefly: (4*2=8)

1- How was Jenner's apprenticeship useful in building his career?

2- Why do the soldiers charge at their opponents despite knowing that it was a blunder?

3- How did the army guard the vastness of Chushul?

4- What were the two things that protected him from the rough weather?

5-

Q14 Answer one of the following question in 40 words: (5)

(a) 'Youth is full of sport, Age's breath is short'

Explain this line with the help of an example.

OR

(b) Do you think that Emmeline was right in calling off the suffrage movement during the war years? Give a reason for your answer.

<u>Value based question:-</u> (5)

Q15 Anger is a normal emotion .However , when it gets out of control , It can cause trouble for everyone. Do you know of any useful tip to control anger? What do you do when you are angry about something?

Q.16 Give the meaning of the following words: **(4)**

hark, rebellious, blunder, gallant.

Q17 General awareness:- **(5)**

1. Who is the Academic Director of our school ?

2. What was the name of Ravan's sister?

3. Who was the first Prime Minister of India?

4. In which language was the Ramayana and Mahabharata was written first?

5. Name the country that won the gold medal in men's hockey at the 2016 Olympics?

J.K.G. INTERNATIONAL SCHOOL VIJAY NAGAR

SAMPLE PAPER FOR ANNUAL EXAM (2017-18)

SUBJECT – MATHS

CLASS – VII

Time 3 hrs. **M.M. 80**

Instructions :

- All questions are compulsory.
- Read carefully and do neatly
- The question paper consists of 30 questions divided into 5 sections
- **Section A** contains 5 questions of 1 mark each , **Section B** contains 7questions of 2 marks each , **section C** contains 8 questions of 3 marks each , **Section D** contains 8 questions of 4 marks each , **Section E –**General Awareness(Reasoning) contains 2 questions of 5 marks

SECTION – A **(5 X 1)**

Q.1. What will be the Additive Inverse of $\frac{8}{12}$

Q.2 what is the numeral coefficient of x^2 in $2zx^2$

Q.3. Find the circumference of a circle of radius 28mm?

Q.4. Name a triangle with only line symmetry and no rotational symmetry of order more than 1 .

Q.5. Express 50000000 in standard form.

SECTION – B **(7X 2)**

Q.6. Can we have a rotational symmetry of order more than 1 whose angle of rotation is 45^0?

Q.7. Draw the net of (a) Cone (b) square pyramid

Q.8. Add : 5m - 7n , 3n - 4m + 2 , 2m- 3n - 5

Q.9 The perimeter of rectangular sheet is 100 cm .If the length is 35cm .Find its breadth .

Q.10 . Find 20 % of Rs.2500

Q.11. Find the rational numbers between -2 and -1 .

Q.12. Simplify : $(3^0 \times 2^0) \times 5^0$

SECTION – C (8 X 3)

Q.13. What should be Subtracted from 2a + 8b + 10 to get -3a + 7b + 16 ?

Q.14. From a circular sheet of radius 4 cm , a circle of radius 3 cm is removed . Find the area of the remaining sheet . ($\pi = 3.14$)

Q.15. (a) Draw $\frac{-7}{4}$ on number line .

(b) Rewrite $\frac{-25}{45}$ in simplest form.

Q.16. Find the whole quantity if 40 % of it is 500 Km.

Q.17.

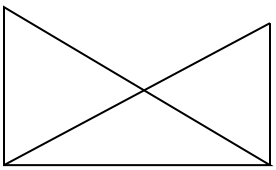

Draw triangle with PQ =QR = PR = 5cm .

Q.18. Which one is greater 8^2 or 2^8 ?

Q.19 . DA is perpendicular to AB , CB perpendicular to AB and

AC = BD . State three pairs of equal parts in triangle ABC and DAB .

Q.20. Complete the table

Shape	Order of rotation	Angle of rotation
Square		
Rhombus		
Regular pentagon		

SECTION – D (8X 4)

Q.21. If p = -10 , Find the value of $p^2 - 2p - 100$

Q.22. (a) Find $-2\frac{1}{3} + 4\frac{3}{5}$

(b) $\frac{3}{13} \div \frac{-4}{65}$

Q.23. What rate gives Rs.280 as interest on a sum of Rs. 56000 in 2 years .

Q.24. Construct Triangle PQR if PQ = 5cm angle PQR = 105^0 and angle QRP = 40^0

Q.25. Draw an oblique sketch of cuboid of dimension 5 cm X 3 Cm X 2 cm.

Q.26. How many times a wheel of radius 28 cm must rotate to go 352 m ?

Q.27.

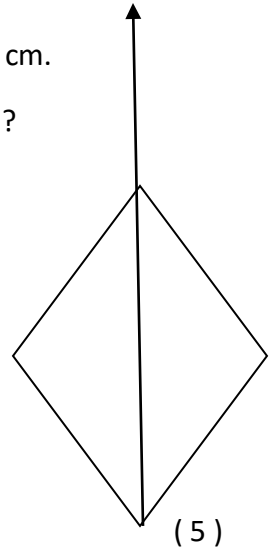

Ray AZ bisect angle DAB as well as angle DCB .

(1) State three pairs of equal parts in triangle BAC and DAC.

(ii) Is BAC = DAC ? give reason.

(iii) Is AB = AD ? give reason .

Q.28. Simplify : $\frac{3 \ X \ 10 \ X \ 25}{5 \ X \ 6}$

SECTION – E (5)

Q.29 Nisha chose a certain number and subtracted 308 from it . Then she added 3008 to that difference. Her final answer was 30008 . what number did Nisha choose at the beginning?

(a) 29708 (b) 28308 (c) 27308 (d) 32708

Q.30. In a number 5904627813 first and sixth digits are interchanged : and similarly the position of second and seventh digits and so on are interchanged . which of the following will be the 4th digit from the right after new arrangement?

(a) 4 (b) 0 (c) 1 (d) 9

J.K.G. International School, Vijay Nagar
Half yearly Examination (2017-2018)
CLASS – VII
SAMPLE PAPER

Time: 3 hrs. **SCIENCE** **M.M 80**

GENERAL INSTRUCTION:

(i) All questions are compulsory.
(ii) Question numbers 1 to 2 in section A are one mark question. These are to be answered in one word or in one sentence.
(iii) Question number 3 to 5 are two marks questions. These are to be answered in about 30 words each.
(iv) Question number 6 to 15 are three marks questions. These are to be answered in about 50 words each.
(v) Question number 16 to 21 are five marks questions. These are to be answered in about 70
Words each.
(vi) In section B question number 22 to 27 are explanatory questions based on practical skills and each question carries two marks.

Section-A

Q-1 What is the relation between Celsius and Fahrenheit scale? (1)
Q-2 Which acid is found in Apple? (1)
Q-3 Why is blood donation not harmful for the donor ? (2)
Q-4 All alkalis are basses but all basses are not alkalis. Explain. (2)
Q-5 What are the two causes of excessive flow of electric current? (2)
Q-6 What is osmosis? Why is it important for plants? (3)
Q-7 What are leucocytes? Why are they important for our body? (3)
Q-8 What are stock and scion. Name the method of cultivation where these terms are used. (3)
Q-9 What is rainwater harvesting? Explain with diagram. (3)
Q-10 How can you distinguish between plane mirror, concave mirror and convex mirror without touching them? (3)
Q-11 Write two effects of application of heat. What is the relation between joules and calories? (3)
Q-12 Write three major sources of sewage. What are the harmful effects of it? (3)
Q-13 When do we celebrate World Water Day? Why should we celebrate this day? (3)
Q-14 What should we do to maintain sanitation at the public places?

Q-15 Explain the flow of energy in a food chain. (3)
Q-16 Give reason:
a) The fire fighting suits are always bright and shiny.
b) Slabs of ice are covered with gunny bags. c) Igloos are double-walled houses. (5)
Q-17 a) Name the products obtained when acids react with metal carbonates. Write the chemical

reaction of it. b) Give an example to show that hydrogen gas is produced when acid reacts with metal. (5)

Q-18 What is the principle on which an electric bell works? Draw a circuit diagram to explain it. (5)

Q-19 How can you show that white light is a mixture of seven colour? Draw a diagram to show it.

Q-20 a) Explain the interdependence of plants and animals in a forest.

b) Why is forest so important to us?

GENERAL AWERNESS QUESTIONS

Q-21 a) what is the speciality of resurrection fern?

b) What is cellular leap forging?

c) What is an exoplanet?

d) Which is type of food the 'kimchi salad' is?

e) What is the name given to the study of past? (5)

Section-B

Q-22 Two identical tin cans are kept in Sun. If one of them is painted black and another white, which one will be heated first ? Why? (2)

Q-23 Liquid A is added drop by drop to Phenolphthalein solution. The pink colour of the solution disappears but colour appear again when liquid B is added to it. What is A & B? Give reason.

Q-24 why do you feel a throbbing sensation when you touch the inner side of your left wrist? What is the normal pulse beat of human being?

(2) Q-25 Show the electrical components required to make a closed circuit with the help of a diagram. (2)

Q-26 which device is needed to show the magnetic effect of current? (2)

Q-27 The word AMBULANCE is always written in 'mirror writing'. What will be the 'mirror writing ' of the letter LENS? (2)

J K G INTERNATIONAL SCHOOL

Vijay Nagar, Ghaziabad

Sample Paper

2017-18

Class- VII

Subject – Social Science

Time allowed: 3 hour **Maximum Marks : 80**

General Instructions:

1. **The question paper has 30 questions in all. All questions are compulsory.**
2. **Questions from serial no. 1 to 12 are very short answer type questions. Each question carry one mark.**
3. **Questions from serial no. 13 to 23 are 3 marks each. Answer of these questions should not exceed 80 words each.**
4. **Questions from serial no. 24 to 30 are 5 marks each including Map and G.K questions.**

Answer all the questions given below:

1) From which country did Ibn Batuta travel to India?
2) What are the four means of transport?
3) What are advertisements?
4) What is Manipravalam?
5) Define Hagiography?
6) Where is the one horned rhinoceros found?
7) Name the rivers that drain the velds?
8) In which continent Sahara desert located?
9) What is Gharana?
10) What do you know about Ginning Mill?
11) Give some example of road side stalls.
12) Why do companies show the advertisement again and again?
13) Mention the sources that provide a lot of information about the Delhi Sultanate?
14) Who were the Nayanars and Alvars?
15) Why did Minstrels proclaim the achievements of Heroes?
16) Describe the Briefs and practices of the Nathpanthis, Siddhas and Yogis?
17) How does advertising create discrimination in the society?
18) Describe shopping complexes and malls?

19) What made Swapna sell the cotton to the trader instead of selling at the Korneol cotton market?

20) Describe the climate of the Prairies?

21) Name the trees that grow in Ladakh.

22) Define Desert. What type of clothes the people of Sahara Desert wear?

23) Mention the merits of Railways?

24) Write a short note on the Wildlife of Ganga-Bhahmaputra basin?

25) What are the climatic conditions of the Ladakh?

26) What do the following people do at the Erode cloth market- merchants, weavers, exporters?

27) Why do we know much more about the cultural practices of rulers than about those of ordinary people?

28) Why do you think many teachers rejected prevalent religious beliefs and practices?

29) Map-

On the outline map of South America draw the equator. Mark the countries through which the equator passes.

30) G.K Questions:

1. Who was the first secretary general of the U.N. ?
2. At present how many member nations does the U.N. have?
3. What can produce the fastest wind on Earth?
4. Name the ninth brightest star in the night sky?
5. In which state is the Bokaro Steel plant located?

JKG INTERNATIONAL SCHOOL, VIJAY NAGAR

ANNUAL ASSESSMENT (2017-2018)

PRACTICE PAPER CLASS VII

TIME: 3hrs	**HINDI**	**M.M.80**

निर्देश–

1–इस प्रश्न पत्र के चार खंड है–क,ख,ग,घ।
2–सभी खंडो के प्रश्नों के उत्तर देने अनिवार्य हैं ।
3– यथा संभव सभी प्रश्नों के उत्तर क्रमशः दीजिए ।

(खण्ड–क) अपठित बोध

प्र01) नीचे दिए गए गद्यांश को पढ़कर पूछे गए प्रश्नों के उत्तर लिखिए। (8)

लाल बहादुर शास्त्री का जन्म 2अक्तूबर 1904 को वाराणसी के निकट मुगलसराय में एक निर्धन परिवार में हुआ था।सुख तो शायद इनके भाग्य में आरंभ से ही नहीं लिखा था।इनके पिता शारदा प्रसाद एक साधारण अध्यापक थे।जब लालबहादुर केवल डेढ़ वर्ष के थे. तब इनके पिता की मृत्यु हो गई।आर्थिक कठिनाइयों से घिरे.पिता के स्नेह से वंचित शास्त्री जी की शिक्षा बहुत कष्टमय स्थिति में हुई।बड़ी कठिनाई से मैटिक पास करने के बाद इन्होंने काशी विद्यापीठ से शास्त्री की उपाधि प्राप्त की।फिर गाँधी जी की पुकार पर ये देश के स्वतंत्रता आंदोलन में कूद पड़े।इन्होनें कई बार जेल यात्रा की।इस प्रकार उनके राजनीतिक जीवन की शुरूआत हुई शास्त्री जी का संपूर्ण व्यक्तित्व व जीवन अनूठा था।'जय जवान जय किसान'का नारा देने वाला छोटे कद का,परन्तु विलक्षण व्यक्ति अपनी महान उपलब्धियों व गुणों के कारण सदियों तक याद किया जाएगा।

क) शास्त्री जी का जन्म कहाँ हुआ था? (2)
ख) शास्त्री जी के पिता का व्यवसाय क्या था? (2)
ग) शास्त्री जी का बचपन कैसा था? (2)
घ) उपर्युक्त गद्यांश का उचित शीर्षक लिखिए। (1)
ङ) विलोम शब्द लिखिए–निर्धन (1)

प्र02) नीचे दिए गए पद्यांश को पढ़कर प्रश्नों के उत्तर लिखिए। (7)

हर वस्तु हमें सिखाती है।.
यदि सीखना चाहे हम।।
हर प्राणी में एक शीशा है
, यदि देखना चाहे हम।।

फल देकर पेड़ सीखाते
स्वार्थहीन बन जाओ।

मदर टेरेसा हमें सीखाती
दुखियों को तुम गले लगाओ।।

क) मदर टेरेसा हमें क्या सीखाती हैं? **(2)**

ख) पेड हमें क्या बनने की सीख देते हैं? **(2)**

ग) **'दुखियों'** का **विलोम** शब्द बनाइए। **(1)**

घ) 'दीन' शब्द का समानार्थी बनाइए। **(1)**

ङ) उपर्युक्त पद्यांश का उचित शीर्षक लिखिए। **(1)**

खण्ड–ख व्याकरण

प्र03) निर्देशानुसार उत्तर लिखिए।

1) निम्न वाक्यों की क्रिया बताइए । **(2)**

क)मीरा गा रही है। **ख)**रमेश आम खा रहा है।

2) निम्न वाक्यों के आधार पर विशेषण के भेद बताइए। **(2)**

क)कुछ बच्चे दौड़ रहे हैं।

ख)बाजार से पाँच मीटर कपड़ा ले आओ।

3) निम्न वाक्यों में सर्वनाम के भेद लिखिए। **(2)**

क) यह मेरी गुड़िया है। **ख)** जो गलती करेगा वो सजा पाएगा।

4) निम्न वाक्यों में काल के भेद लिखिए। **(2)**

क) माली पौधे लगाता है। **ख)** मैं कल दिल्ली जाऊँगी।

5) निम्न मुहावरों का अर्थ लिख कर वाक्य बनाइए। **(2)**

क) लकीर का फकीर **ख)** हाथ मलना

6) निम्न वाक्यों में विराम चिह्न लगाइए । **(2)**

क)तुम कब आए **ख)**वाह क्या बात है

7) निम्न शब्दों को शुद्ध करके लिखिए । **(2)**

क)हानी **ख)**परिक्षा

खण्ड–ग पाठ्य पुस्तक

प्र04) गद्यांश को ध्यानपूर्वक पढ़कर प्रश्नों के उत्तर दीजिए। **(5)**

झूठी बदनामी का दाग किस कदर बेचैन किए रहता है यह भुक्तभोगी ही जानता है।उसकी एक ही तमन्ना होती है कि कब फिर से एक और अवसर मिले और वह

अपने–आपको निर्दोष और प्रतिभाशाली सिद्ध कर दिखाए।फिल्म'चक दे इंडिया' का कबीर आठ साल बाद ही सही,ऐसा अवसर मिलने पर अपने दामन पर लगे देशद्रोही के दाग को तो साफ़ करता ही है,महिला हॉकी टीम का दामन खुशियों और उपलब्धियों से भर देता है।

क) गद्यांश के पाठ और लेखक का नाम लिखिए।

ख) कबीर को कितने साल बाद अवसर मिलता हैं?

ग) फिल्म का नाम क्या है?

प्र05) निम्न प्रश्नों के उत्तर लिखिए। **(3×2=6)**

क) मोहम्मद अली जिन्ना ने पाकिस्तान में आकर किसको रहने का निमंत्रण दिया?

ख) गोमुख से क्या निकलती है?

ग) चंदा कौन इकट्ठा कर रहा था और क्यो?

प्र06) निम्नलिखित पद्यांश को पढ़कर पूछे गए प्रश्नों के उत्तर लिखिए। **(5)**

तन से, मन से,वचन से,करो सदा सत्कर्म।
सब धर्मो का सार है,यही है मानव–धर्म।।

कपट,क्रोध,छल,लोभ से रहित प्रेम–व्यवहार
सबसे मिल–जुलकर रहो,सकल विश्व–परिवार।।

क) कवि व कविता का नाम लिखिए।

ख) सब धर्मो का सार क्या है?

ग) विश्व परिवार कैसे बनता है?

प्र07) निम्न प्रश्नों के उत्तर लिखिए। **(6)**

क) जीवन में सबसे अनमोल क्या है?

ख) सकल विश्व–परिवार से कवि का आशय क्या है?

ग) रक्त से अपने खिलाकर लाल बादल का भाव स्पष्ट कीजिए।

प्र08)हमारे समाज में अकसर महिलाओं को पुरूषों से कम आँका जाता है?अपने विचार लिखिए। (मूल्यपरक प्रश्न) **(4)**

खण्ड–घ लेखन

प्र09)अपने छोटे भाई को समय का सदुपयोग बताते हुए पत्र लिखिए। **(5)**

या

खेल का सामान उपलब्ध कराने के लिए प्रधानाचार्य को पत्र

प्र010) निम्नलिखित संकेत बिंदुओं के आधार पर 150से 200 शब्दों में निबन्ध लिखिए। **(10)**

क)स्वास्थ्य और व्यायाम (1मनुष्य का अमूल्य धन स्वास्थ्य 2स्वस्थ शरीर के लिए व्यायाम आवश्यक 3 व्यायाम के प्रकार 4 व्यायाम संबधित नियम

ख)वनों का महत्व (1पेड़–पौधों का मनुष्यों से संबंध 2भारतीय संस्कृति में वृक्षों का स्थान 3पेड़–पौधों के बिना जीवन खतरे में 4वन महोत्सव)

प्र011) क्रिसमस पर विद्यालय में आयोजित समारोह की डायरी लिखिए। **(5)**

प्र012)सामान्य ज्ञान पर आधारित प्रश्नों के उत्तर दीजिए) **(5)**

क हिन्दी की लिपि का क्या नाम है?
ख हिन्दी दिवस कब मनाया जाता है?
ग गाजियाबाद की मेयर का क्या नाम है?
घ कर्ण की माँ कौन थी?
ड महाभारत व रामायण किस भाषा में लिखी है?